Represent tenths and hundredths as diagrams

1 Match the representation to the fraction.

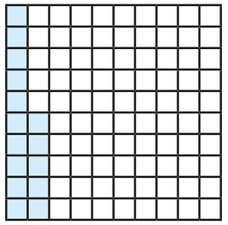

2 tenths

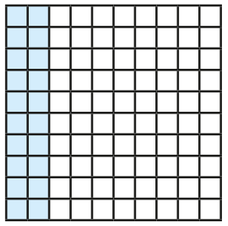

70 hundredths

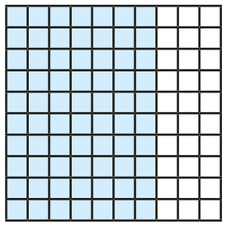

15 hundredths

2 Represent the fractions on the hundred squares.

a)

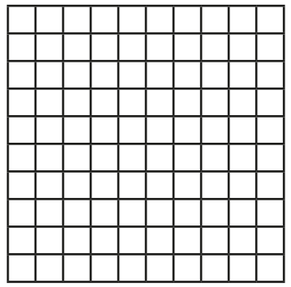

3 tenths

b)

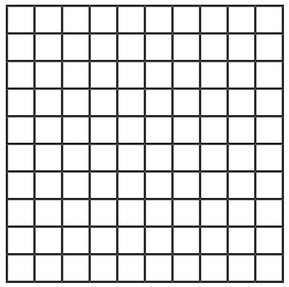

30 hundredths

What do you notice? Discuss with a partner.

3 Huan uses a hundred square to represent 60 hundredths.

Tick the diagrams that represent this.

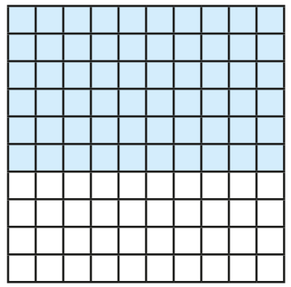

☐

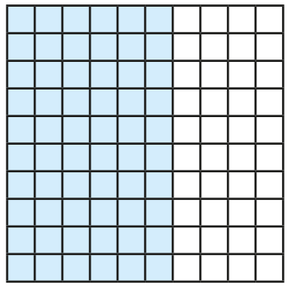

☐

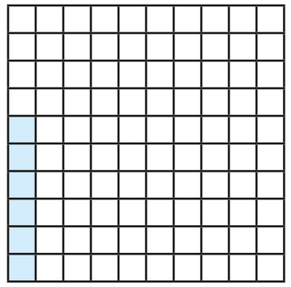

☐

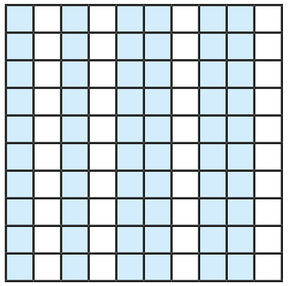

☐

4

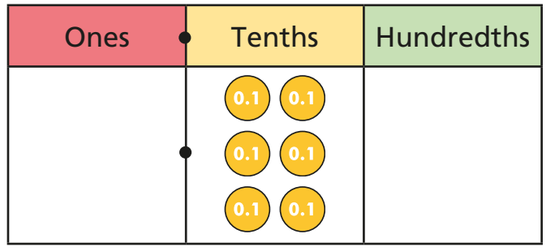

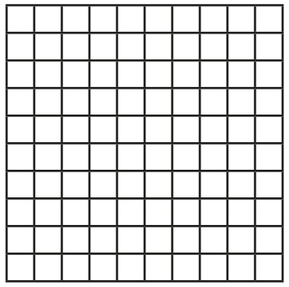

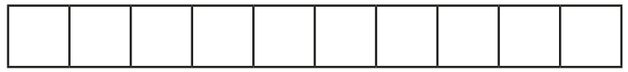

Shade the grids so that each representation shows the same number.

© White Rose Maths 2019

ƒ „

…

…

ƒ „ „ † „ † „

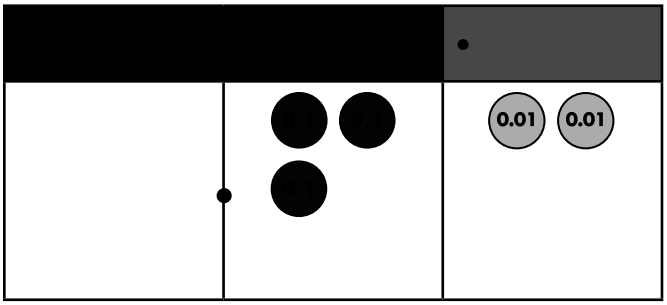

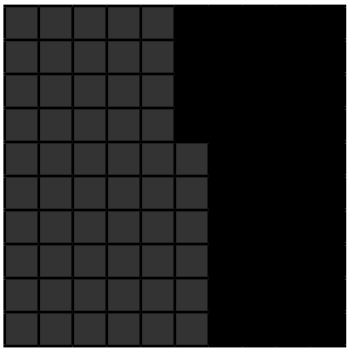

•

‡†

‰ •

†